MiKids MATHS

Numbers 1-6

Foundation

Name : _____ Date : _____

Count and colour 3 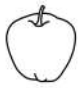 .

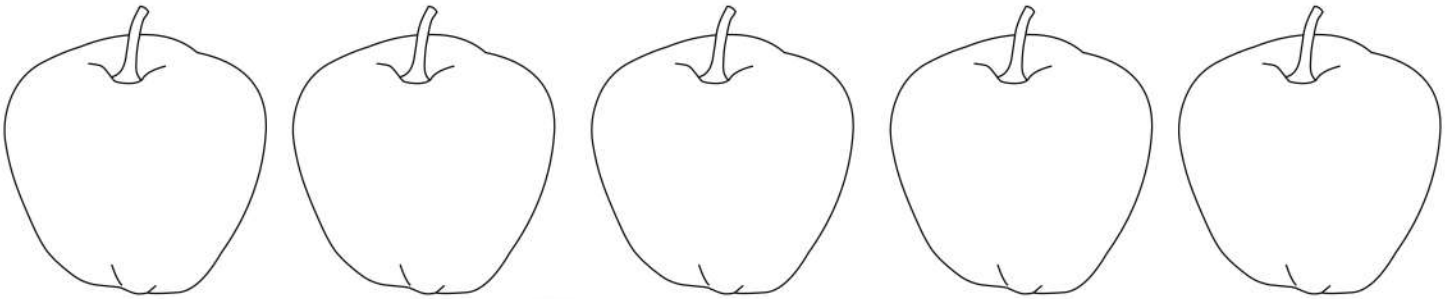

Count and colour 6 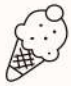 .

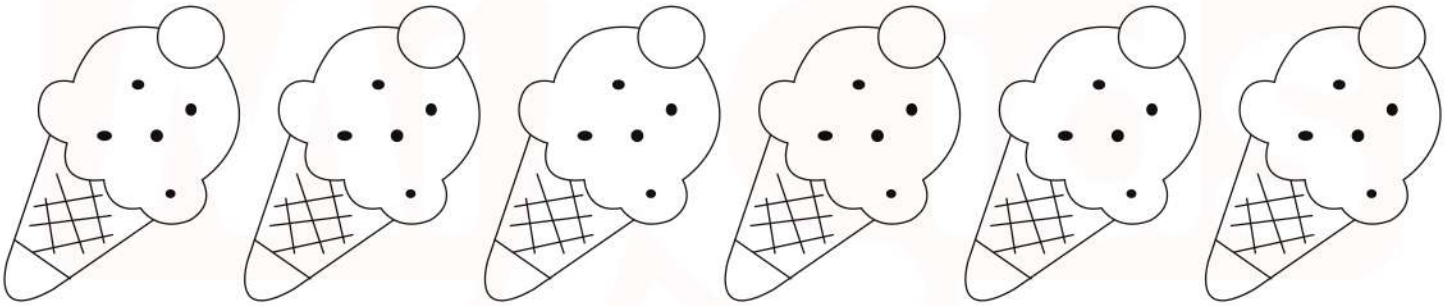

Count and colour 4 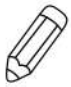 .

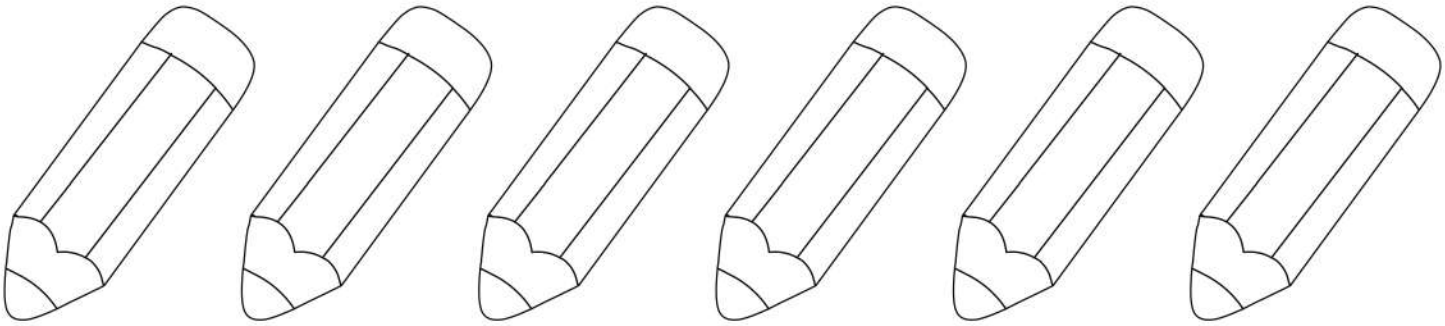

MiKids MATHS

Numbers 1-10

Foundation

Name : _____ Date : _____

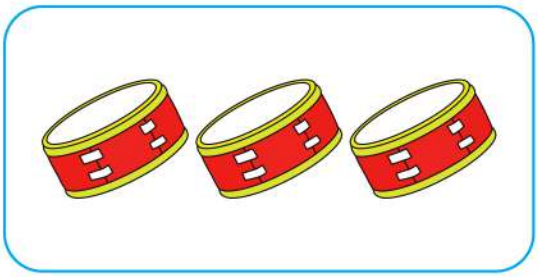

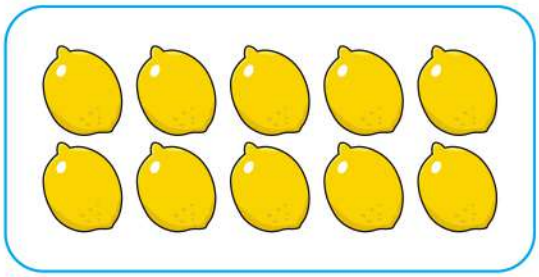

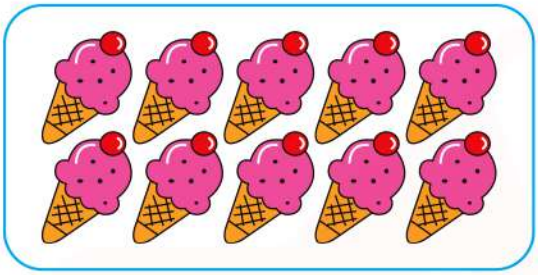

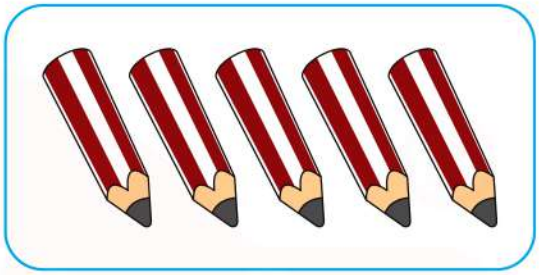

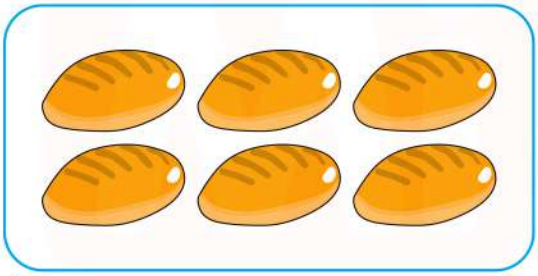

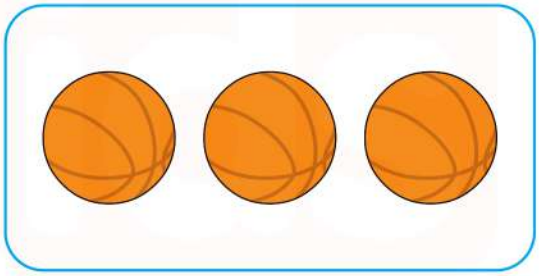

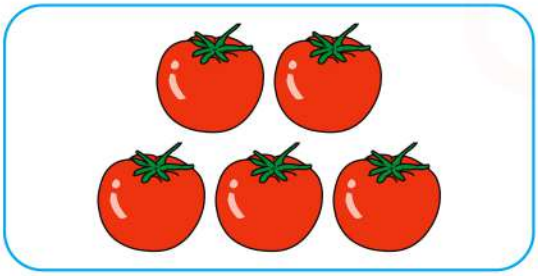

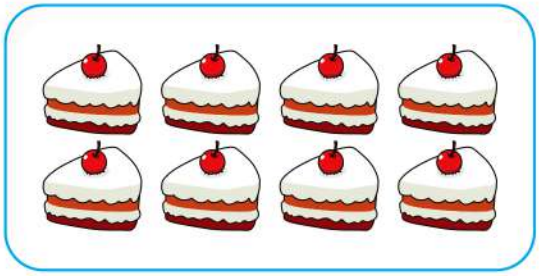

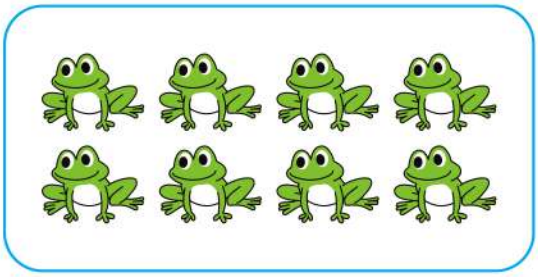

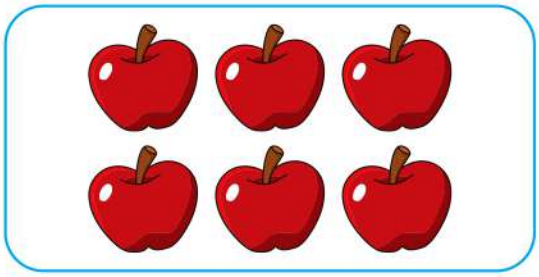

Look at the pictures, count and match the same number of objects.

MiKids MATHS

Colours, shapes and sizes

Foundation

Name : _____ Date : _____

Count, match and write down the correct answer.

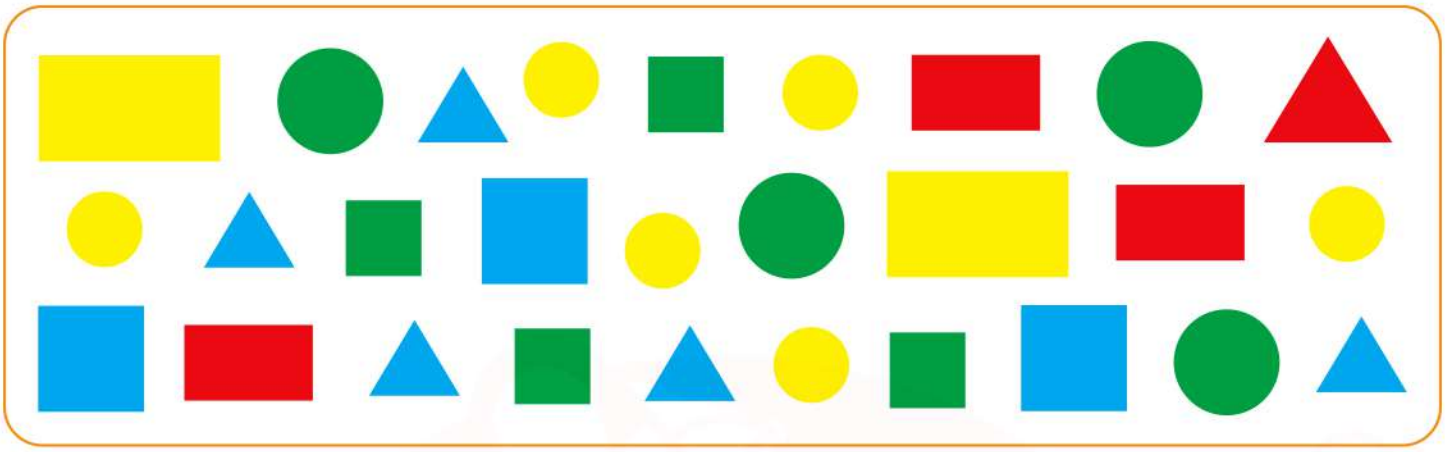

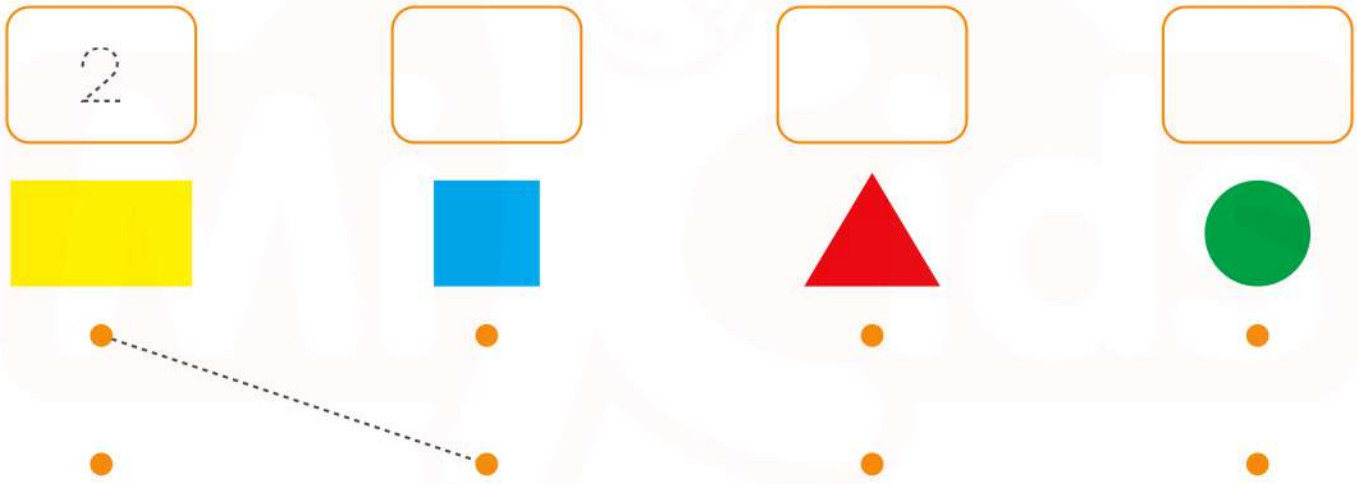

red yellow green blue

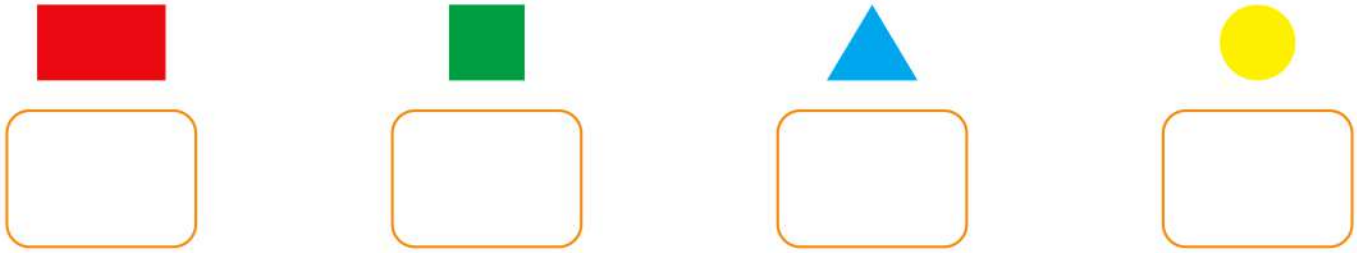

MiKids MATHS

Shapes

Foundation

Name : _____ Date : _____

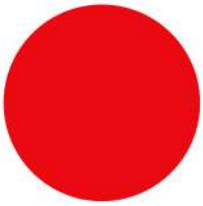

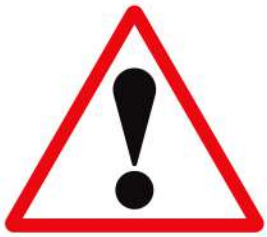

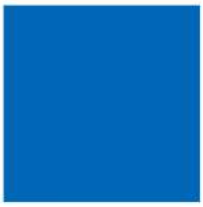

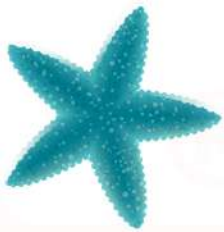

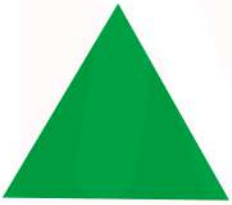

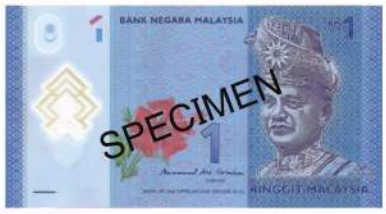

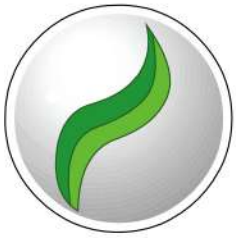

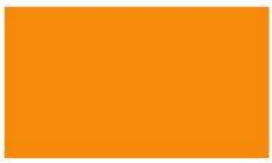

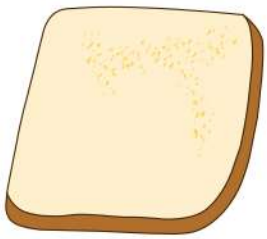

Match the objects that are same in shape.

MiKids MATHS

Tall and short

Foundation

Name : _____ Date : _____

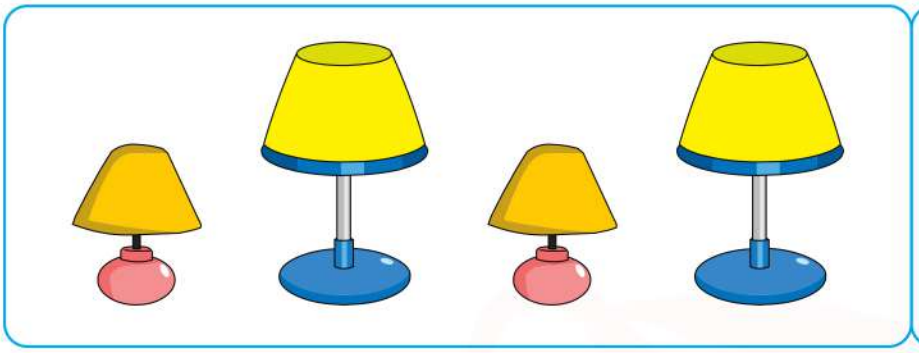

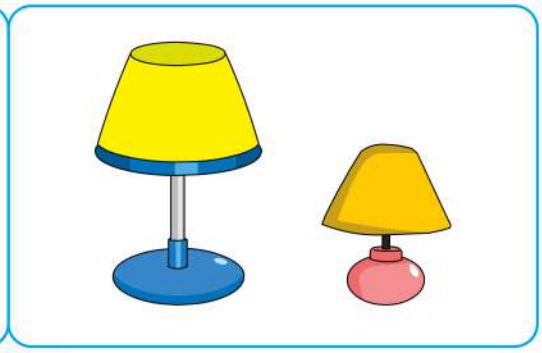

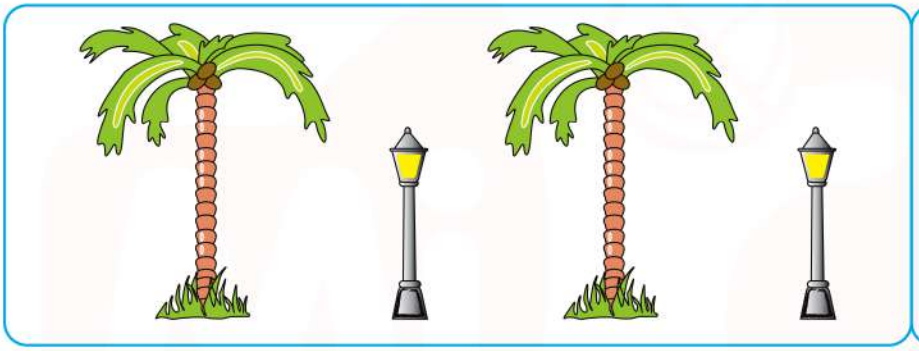

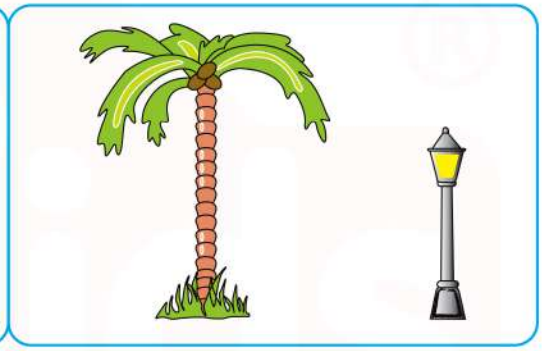

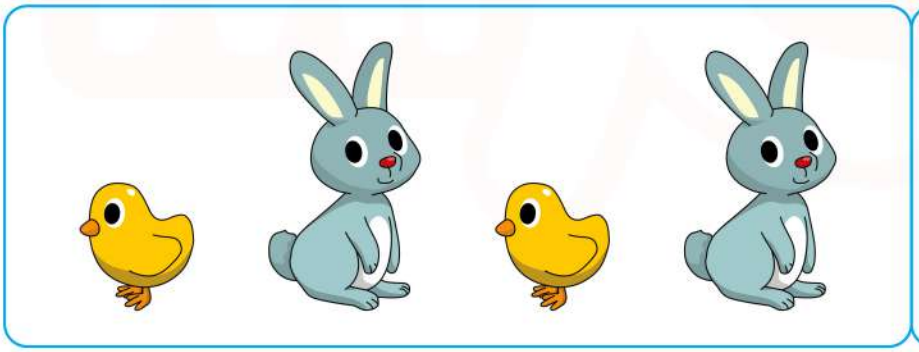

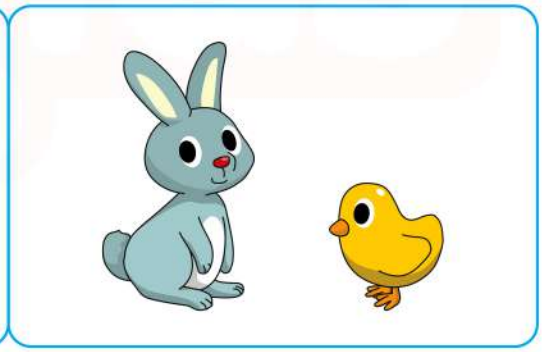

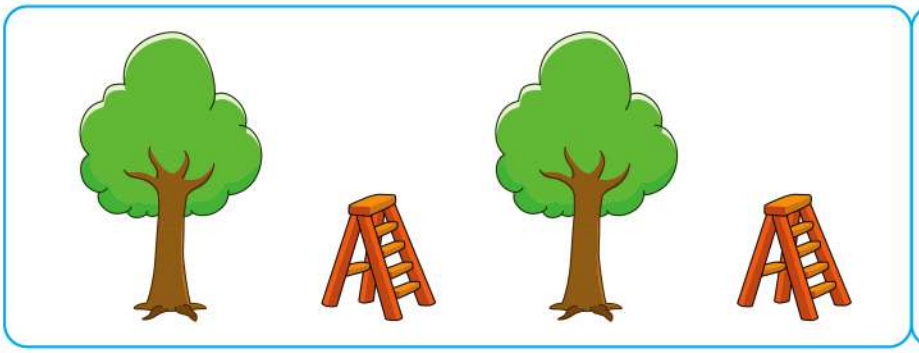

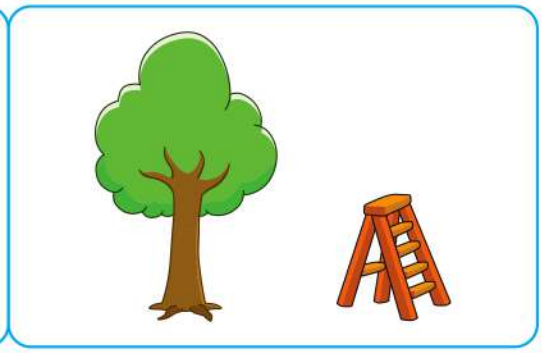

Look at the pattern in each row.
Circle the picture that continues the pattern.

MiKids MATHS

More and less

Foundation

Name : _____ Date : _____

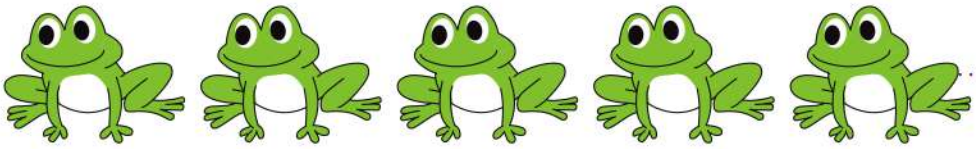

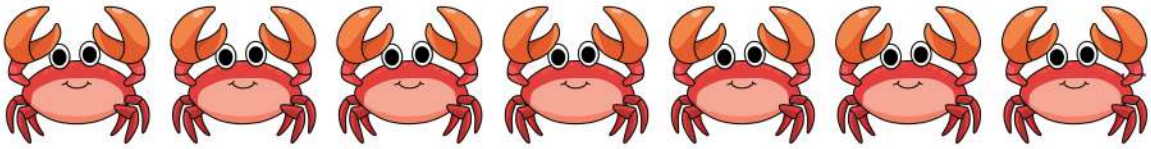

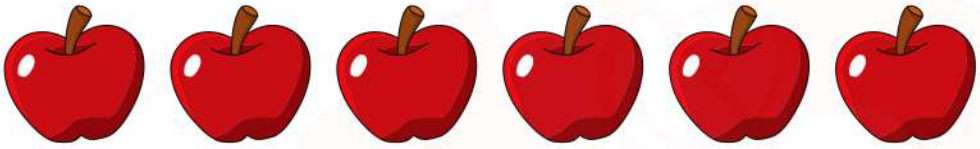

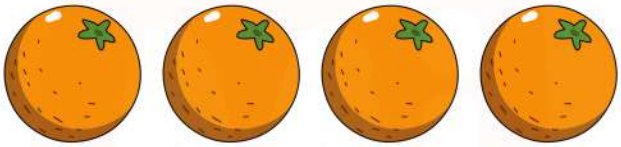

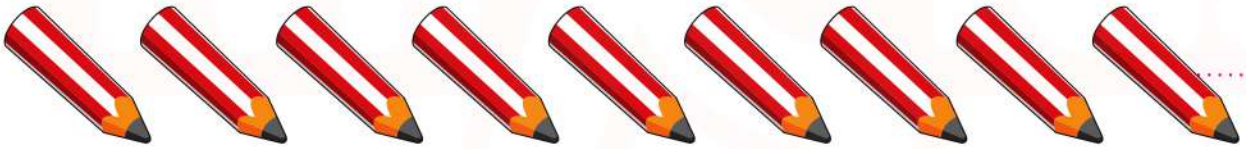

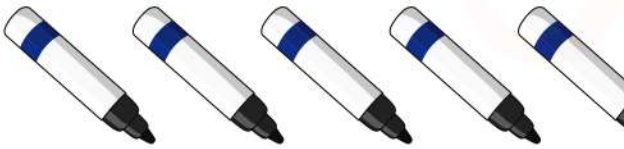

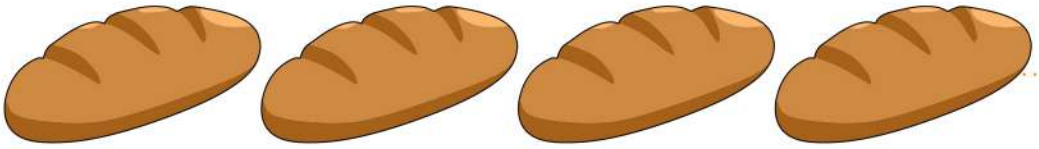

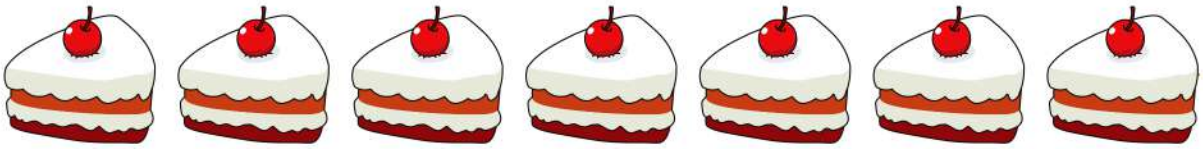

Tick (✓) the set which has more in each row.

MiKids MATHS

More and less

Foundation

Name : _____ Date : _____

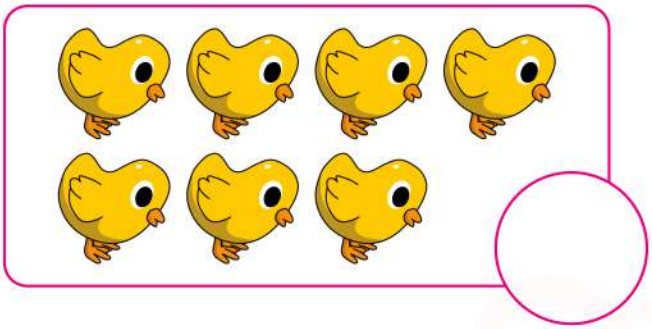

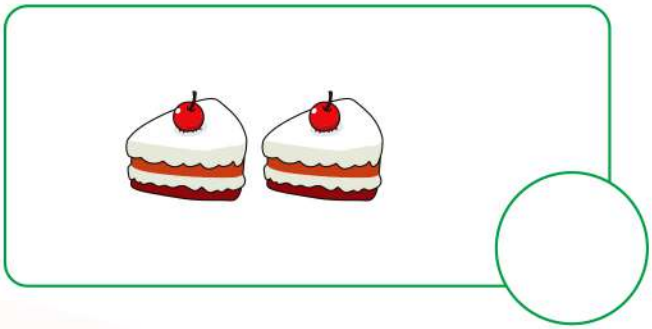

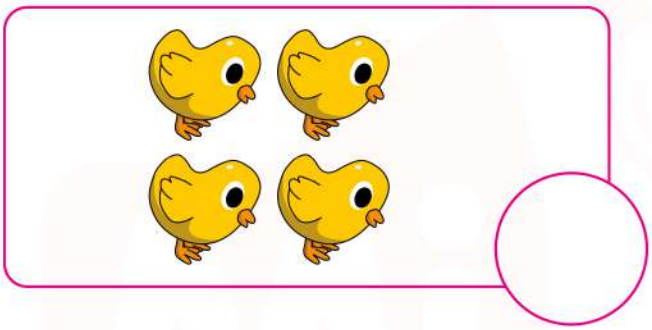

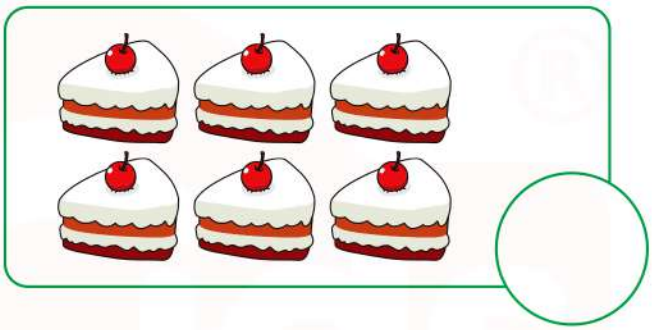

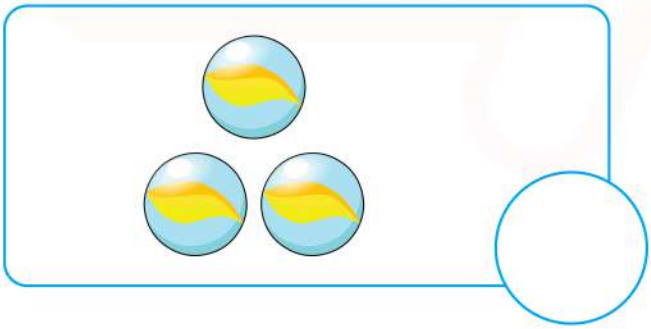

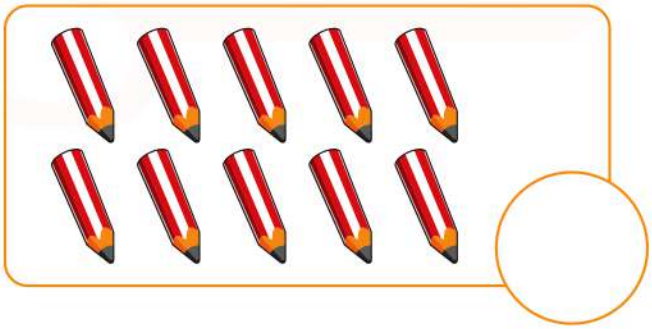

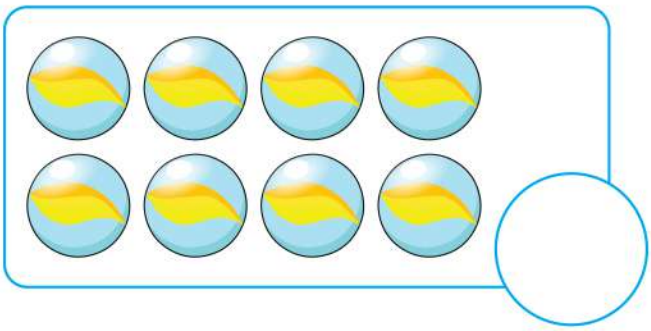

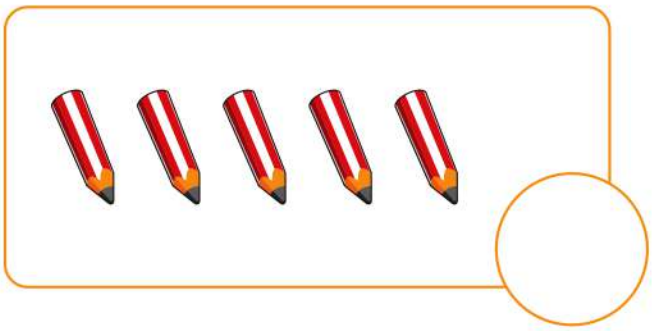

Count and write down the number of objects.
Then, circle the group that has less objects.

MiKids MATHS

More and less

Foundation

Name : _____ Date : _____

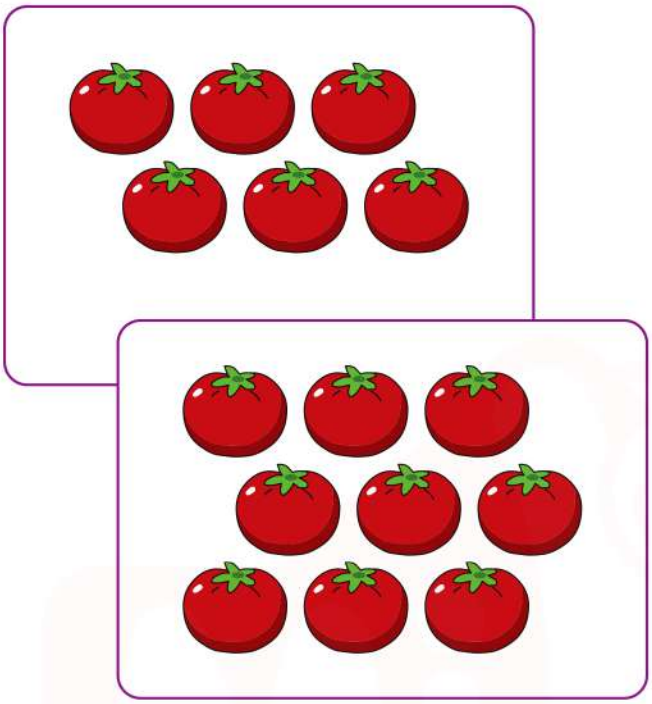

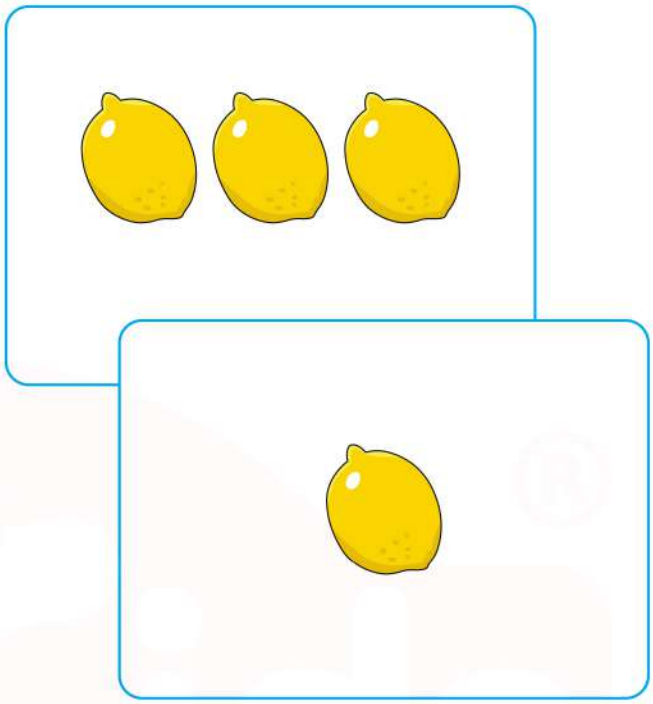

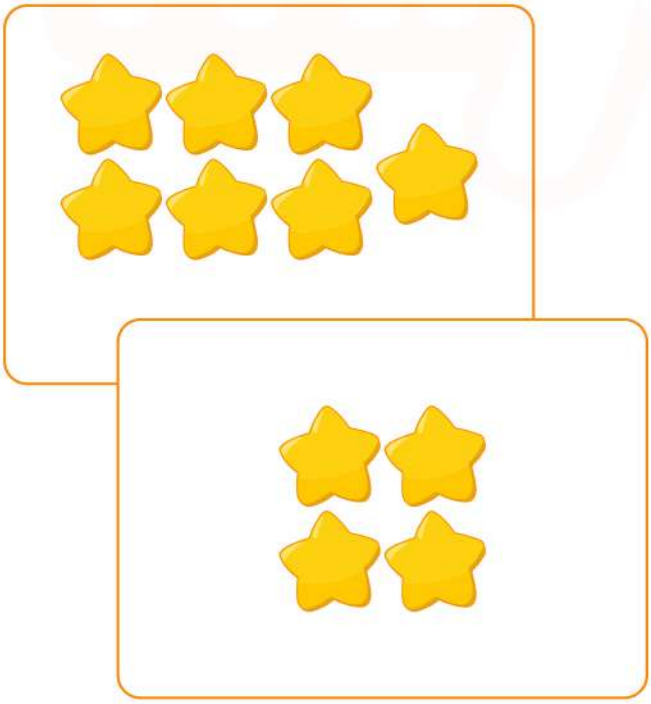

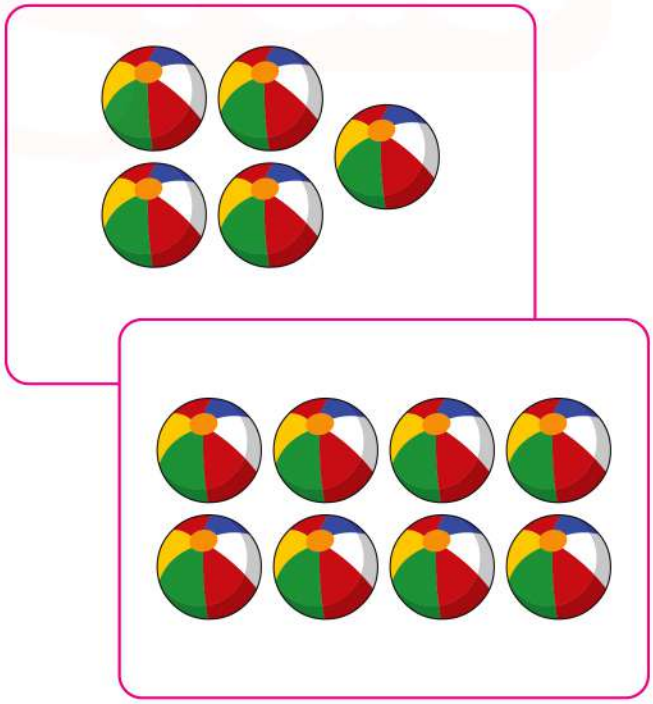

Circle the group that has more objects.